Name: _____ Elapsed time Sheet #1

Elapsed Time

Complete the table by writing the time shown on the clocks and filling in the elapsed time.

Start Time	End Time	Elapsed Time
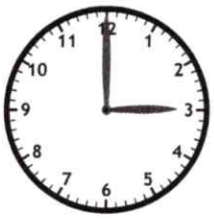 3:00	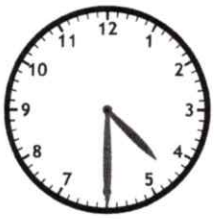 4:30	1 hour and 30 minutes
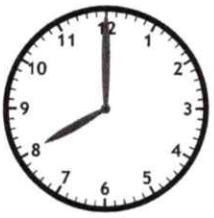 _____	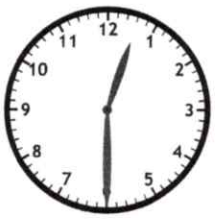 _____	_____
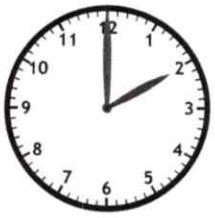 _____	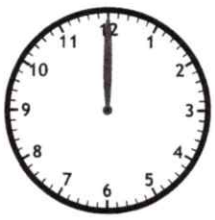 _____	_____
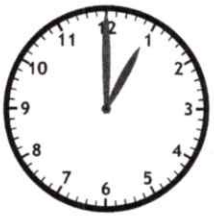 _____	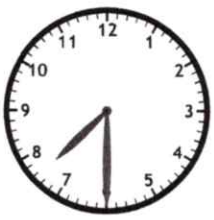 _____	_____